Fractions

FRACTION NUMBER NAME	FRACTION WORD NAME	FRACTION CIRCLE
$\frac{3}{5}$		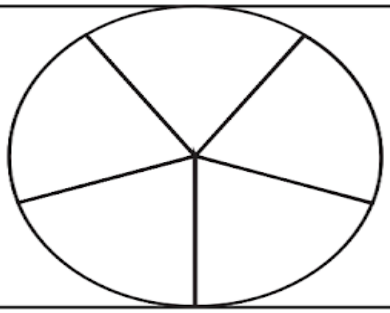
		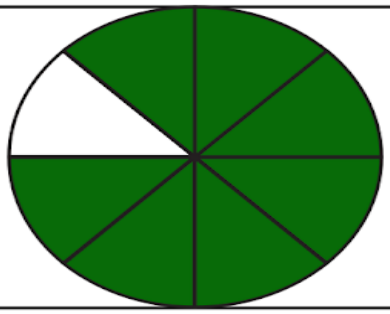
	two-thirds	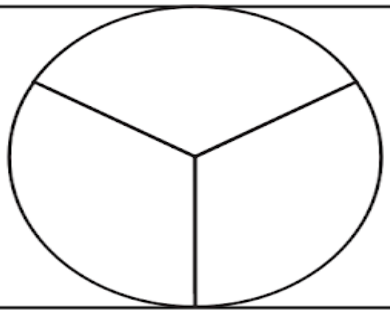
$\frac{3}{6}$		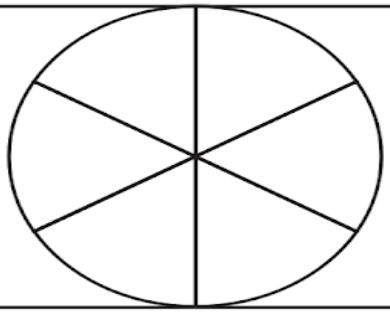
$\frac{4}{7}$		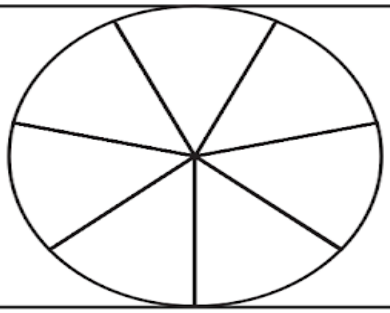
		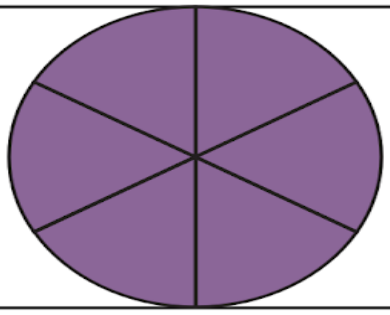